Perspectiva cónica

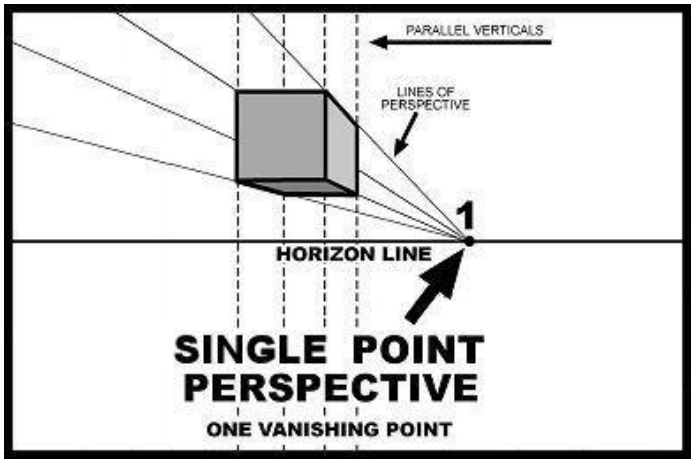

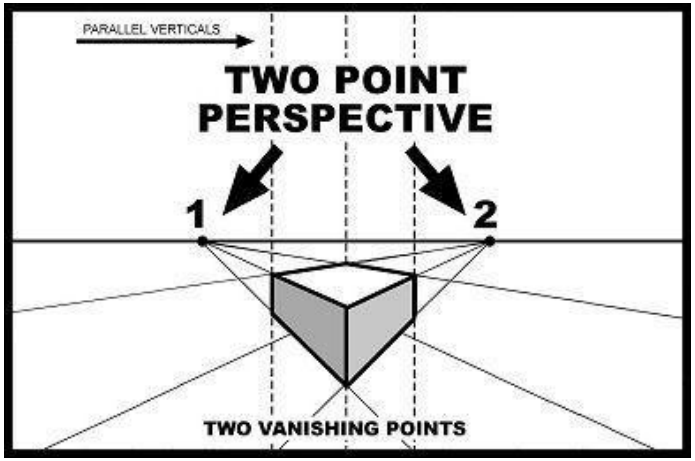

Frontal→ un punto de fuga
*una cara paralela al observador

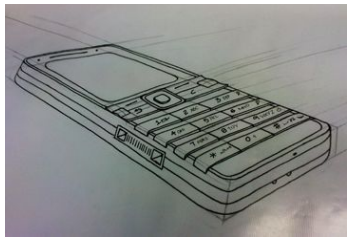

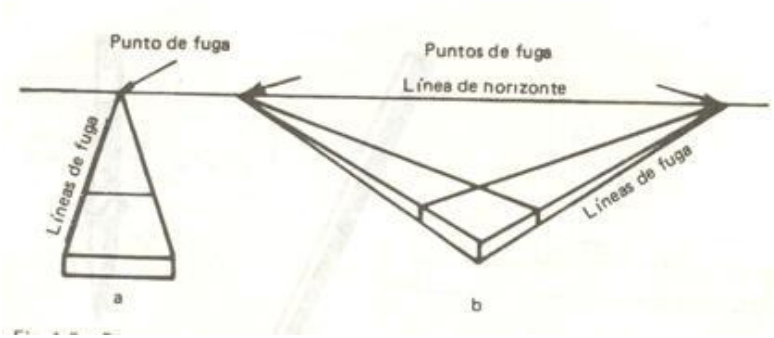

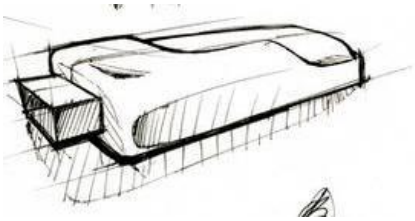

Oblicua→ dos puntos de fuga
*una arista paralela al espectador

-Elige un objeto electrónico sencillo: mp3, pendrive, cámara fotos…
-Dibújalo en perspectiva cónica frontal
-Dibújalo en perspectiva cónica oblicua

Diseña un edificio moderno MINIMALISTA

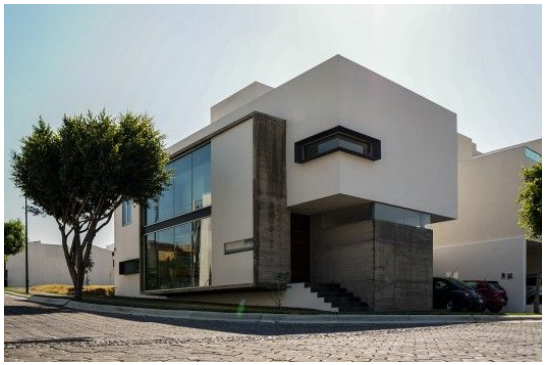

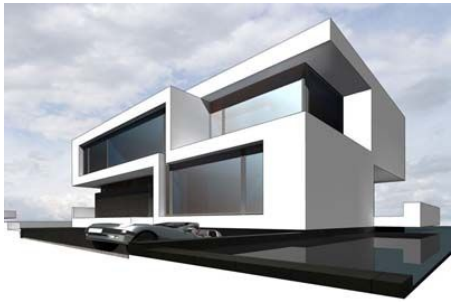

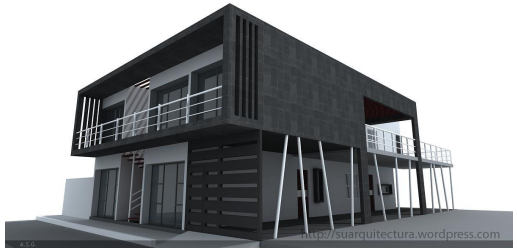

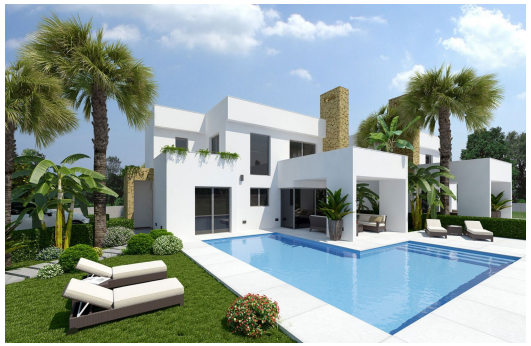

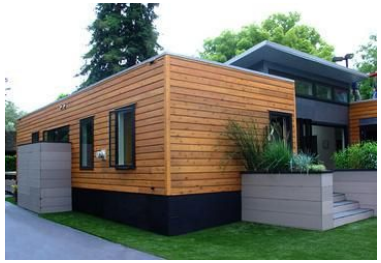

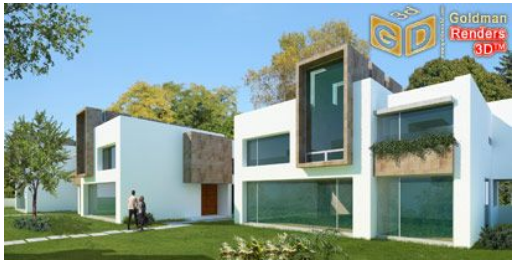

El **minimalismo** es la tendencia de **reducir a lo esencial,** sin **elementos decorativos** sobrantes, para sobresalir por su geometría y su **simpleza**

-En las fachadas sobresalen las **líneas rectas** y **bloques** de **formas simples**.

-Desde el color se tiende a la **monocromía** de **tonos suaves** predominando el blanco y el crudo.

-Siempre creando c**ontrastes de materiales y texturas** diferentes.

Diseña un edificio moderno MINIMALISTA

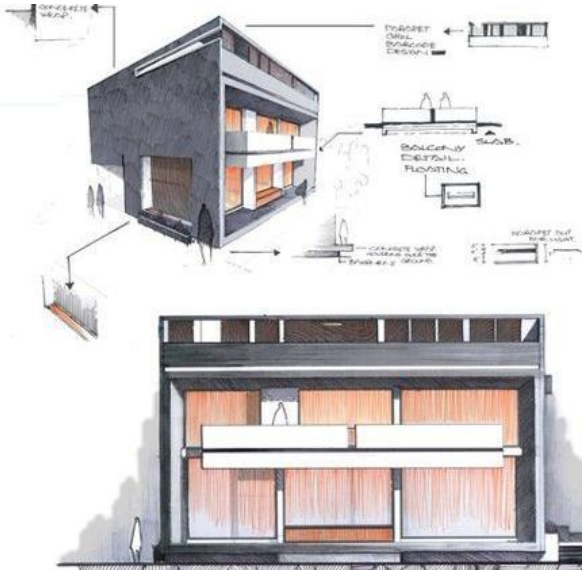

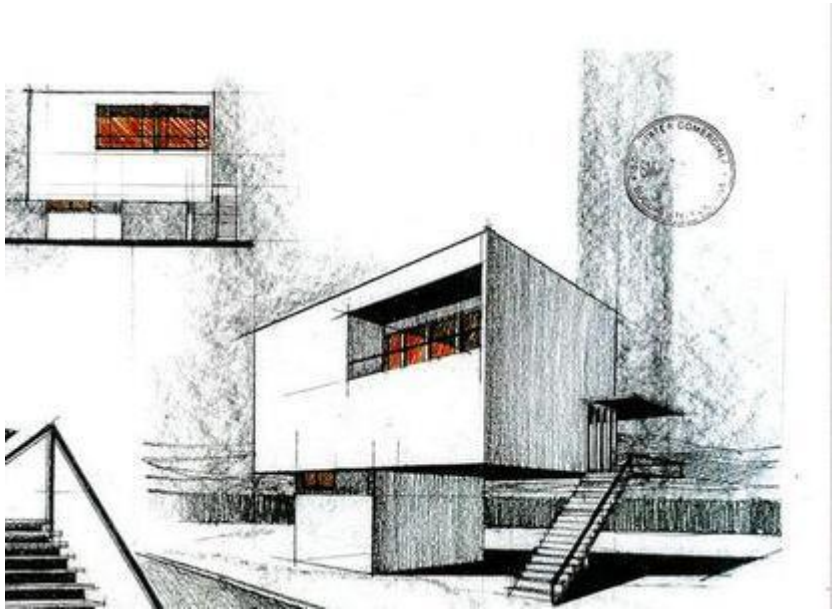

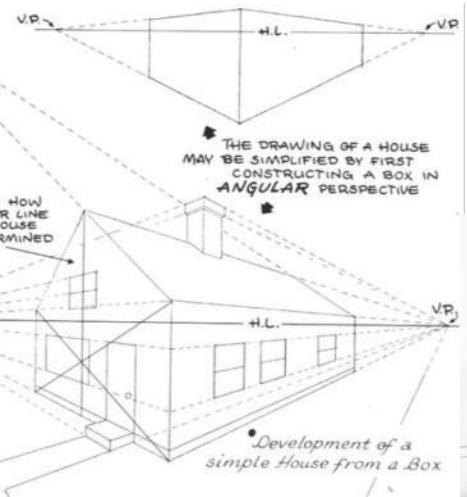

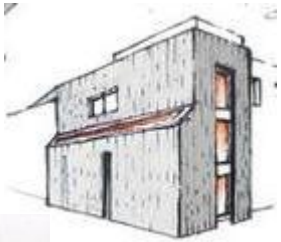

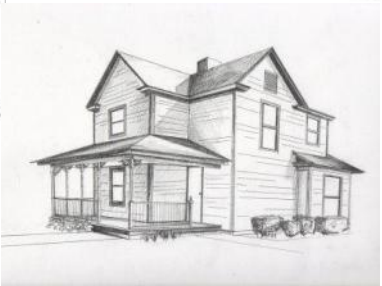

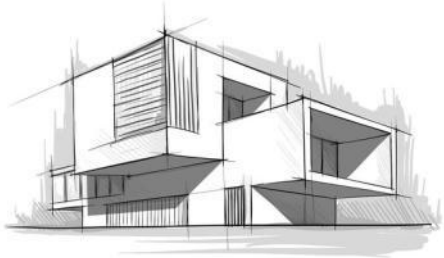

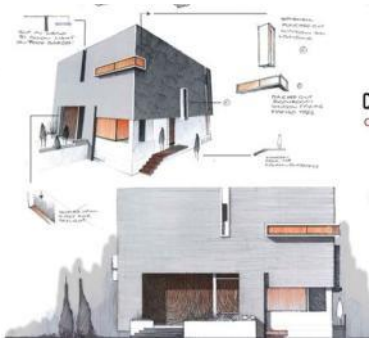

https://www.youtube.com/watch?v=IlukyYXJkd0

-dibuja el alzado de la fachada principal

-a partir de él dibuja el edificio completo en perspectiva cónica oblicua

requisitos del proyecto a entregar

-2 alturas
-varios volúmenes

-colorear con lápices de madera y/o pasteles
-ventanas con reflejos
-texturas de materiales (ladrillo, piedra, madera)
https://www.youtube.com/watch?v=c_XkC_9A_vs

-sombras (elegir lado de luz)
-paisaje

https://www.youtube.com/watch?v=G6AnG0edxU4

https://www.youtube.com/watch?v=kdII1q72sZw

https://www.youtube.com/watch?v=2-gc5gjAHu0

https://www.youtube.com/watch?v=NZ0IgP25sV8

https://www.youtube.com/watch?v=R2c5wJR4y0E

https://www.youtube.com/watch?v=CeIVWzi1LN0

https://www.youtube.com/watch?v=rX6XfCMRYU0

https://www.youtube.com/watch?v=5KpuxmdzZUQ

https://www.youtube.com/watch?v=FUXghKuJAgw

1º dibuja un edificio de un bloque

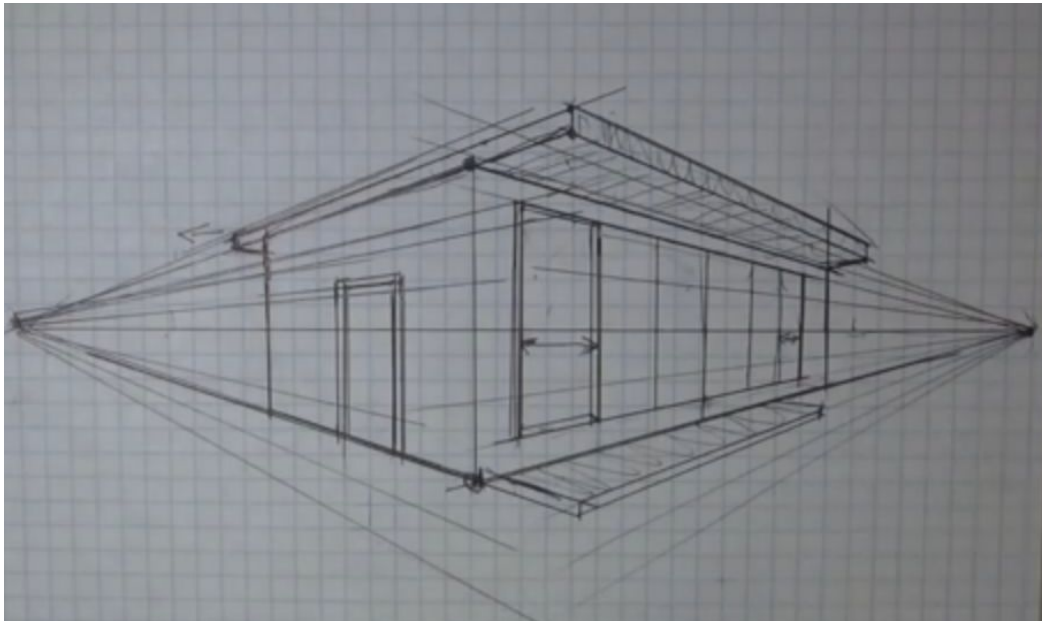

una o más alturas

dibuja alero y acera, como en la imagen

2ºañade un segundo bloque

al lado

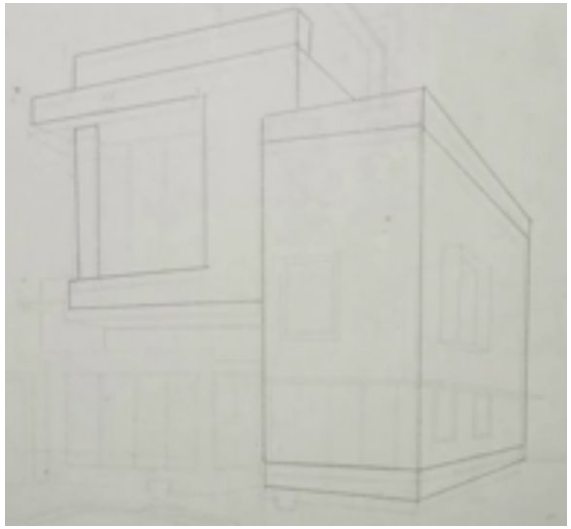

o superpuesto

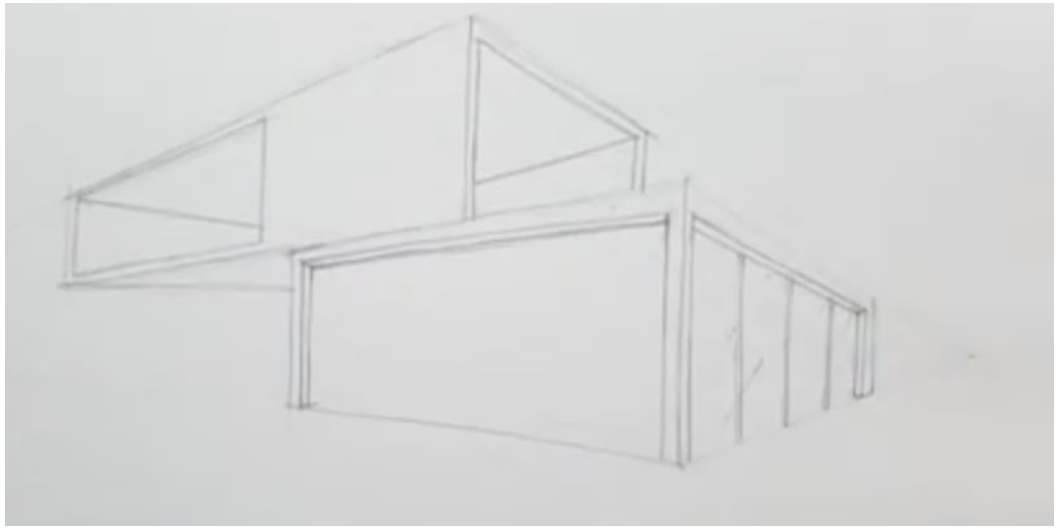

puedes añadirle más bloques u otros elementos externos

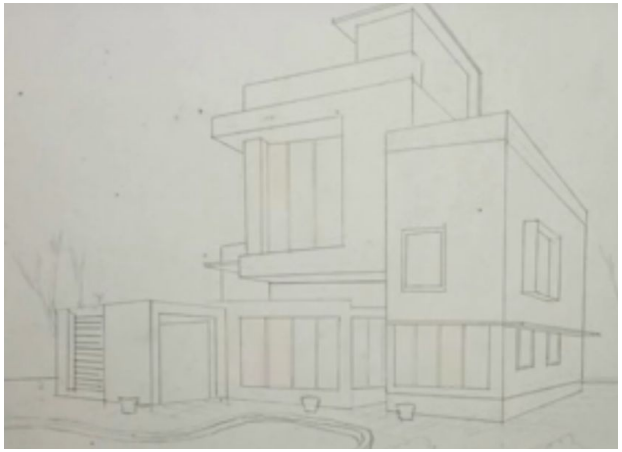

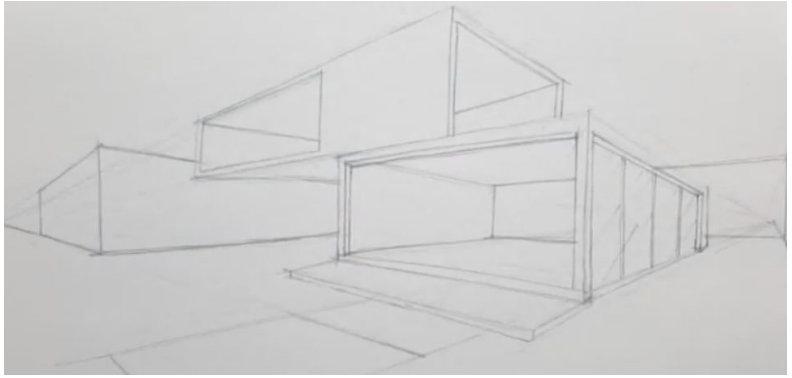

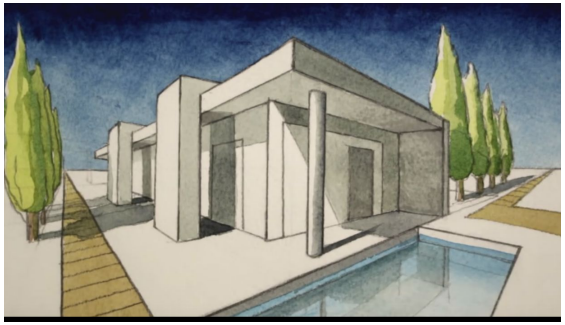

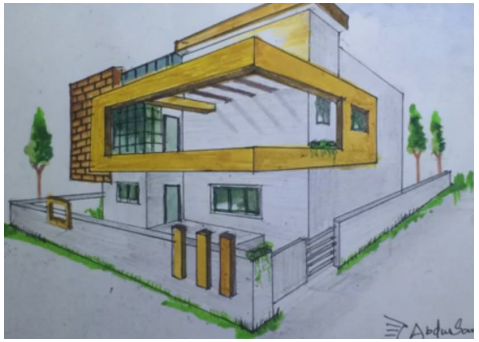

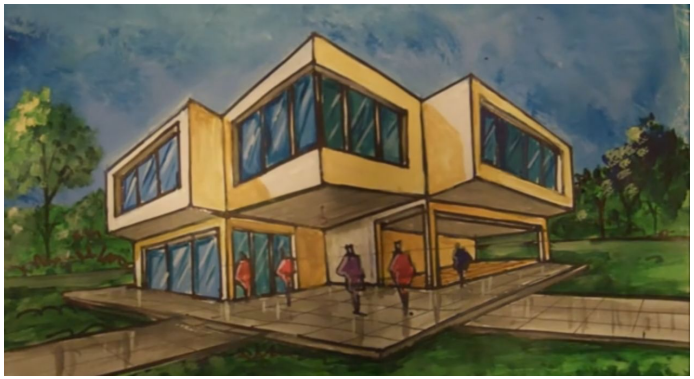

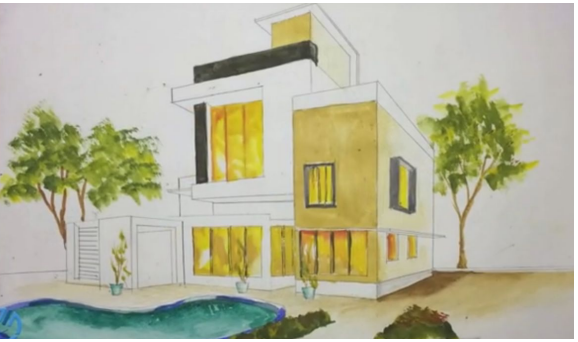

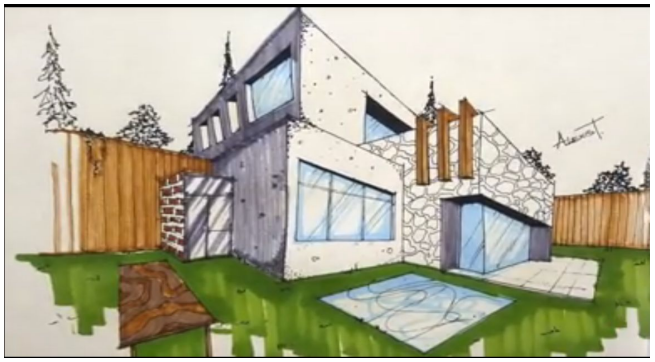

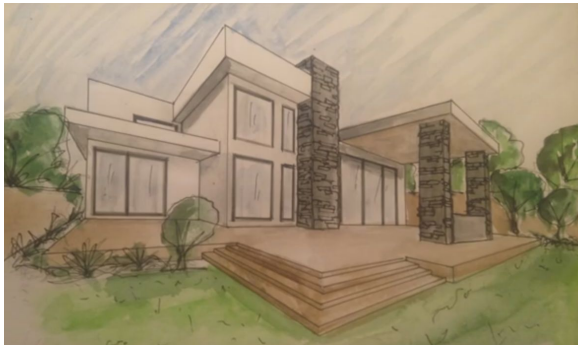

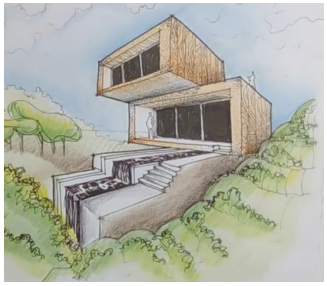

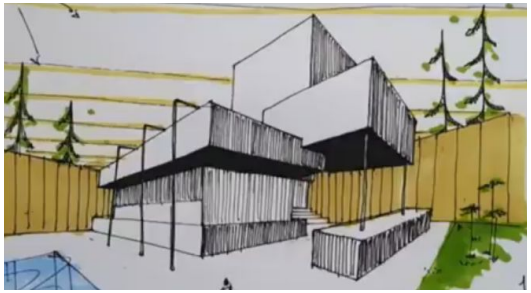

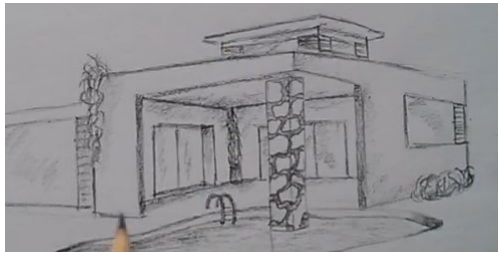

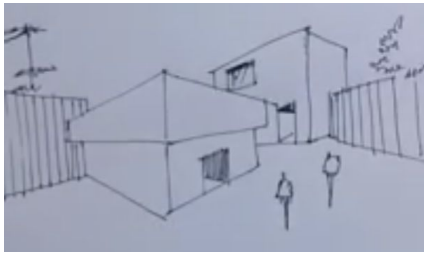

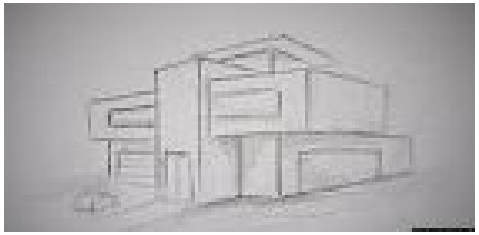

-dibuja huecos,
puertas y ventanas

Diseña un edificio moderno MINIMALISTA

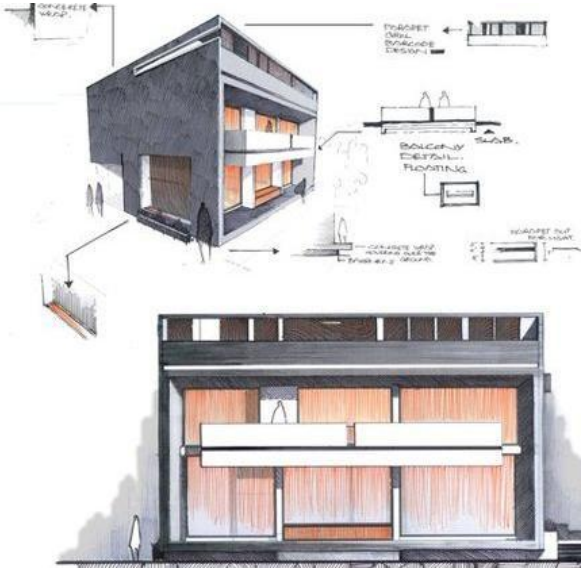

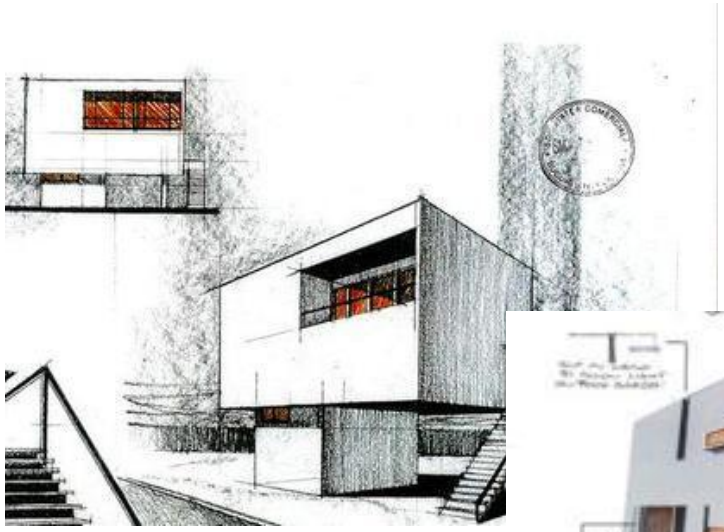

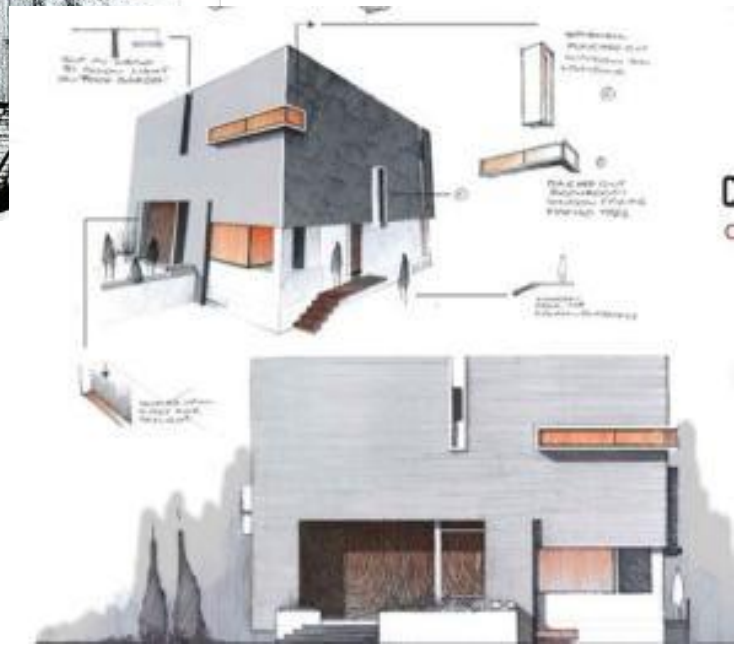

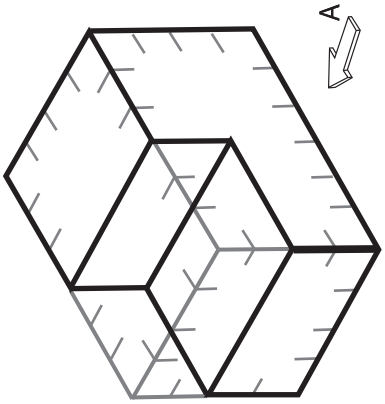

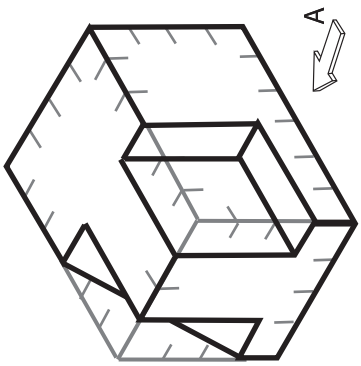

-dibuja el <u>alzado</u> de la fachada principal

-aplica colores texturas

https://www.youtube.com/watch?v=IlukyYXJkd0

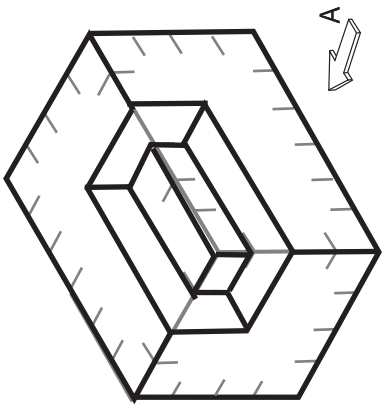

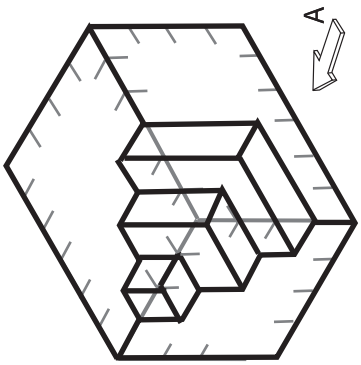

OJO!!: Este pieza contiene aristas ocultas en alguna de sus vistas.Debes representarlas con líneas discontinuas.

Apellido Apellido, Nombre	Fecha

Nº Lista y grupo		Título de la lámina
	LASLAMINAS.ES	Vistas Diédricas de piezas 1

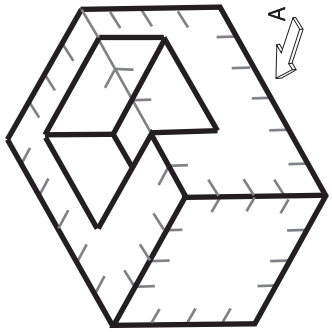

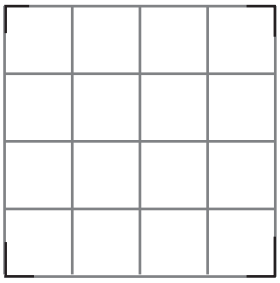

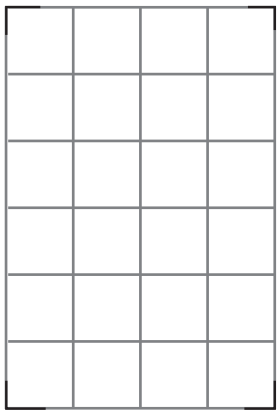

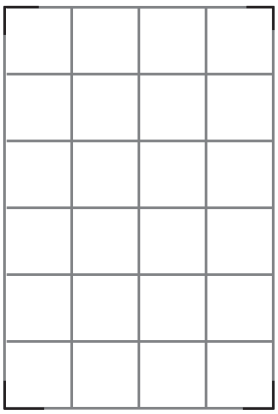

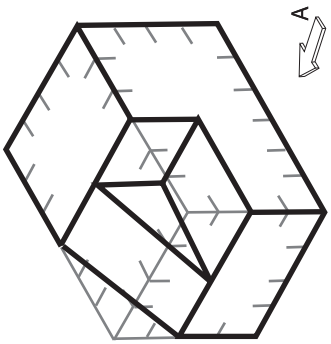

OJO!!: Este pieza contiene aristas ocultas en alguna de sus vistas.Debes representarlas con líneas discontinuas.

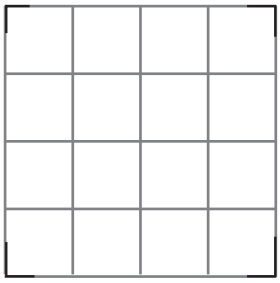

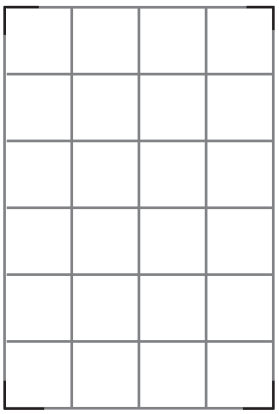

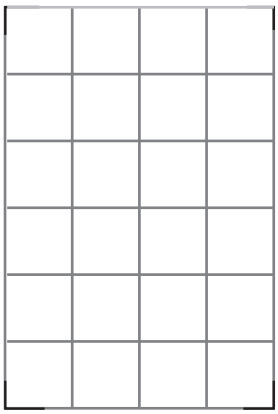

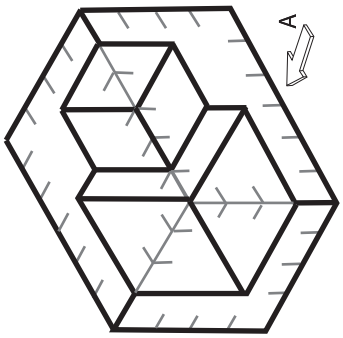

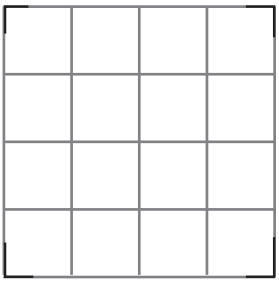

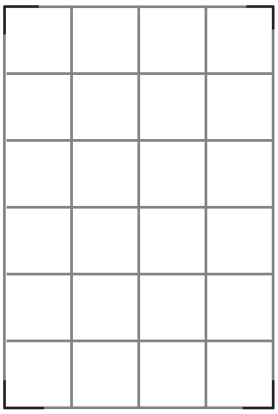

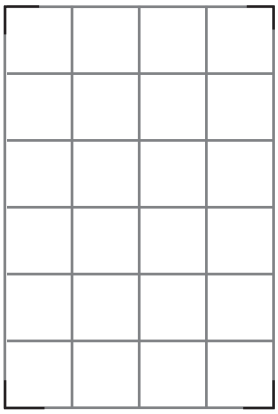

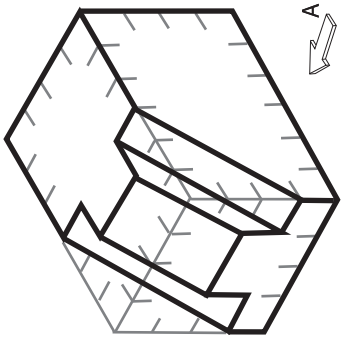

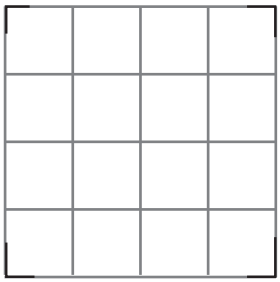

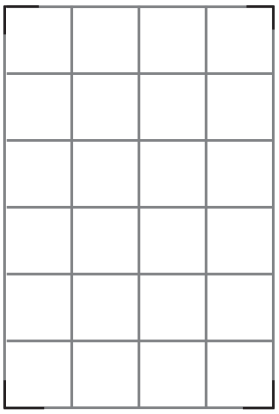

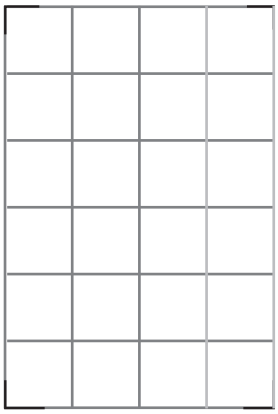

Apellido Apellido, Nombre	Fecha

Nº Lista y grupo		Título de la lámina
	LASLAMINAS.ES	Vistas Diédricas de piezas 2

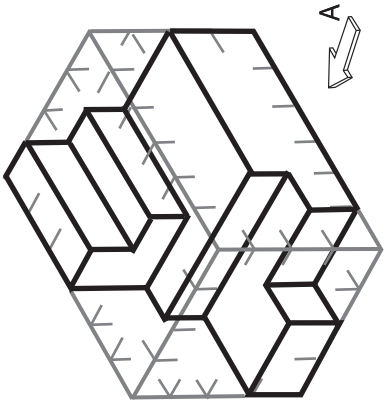

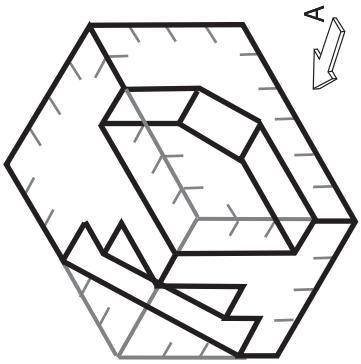

OJO!!: Este pieza contiene aristas ocultas en alguna de sus vistas.Debes representarlas con líneas discontinuas.

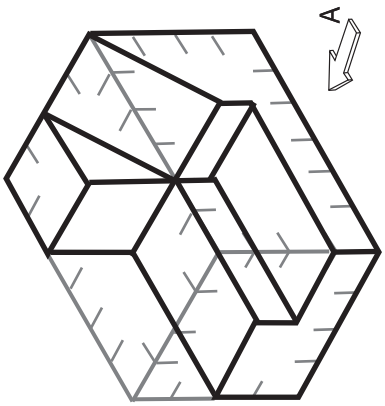

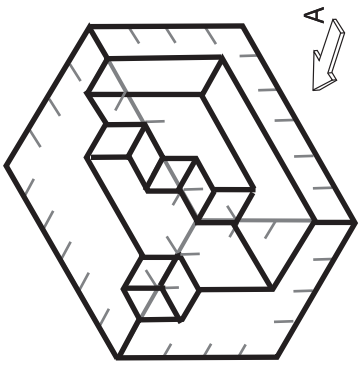

Apellido Apellido, Nombre	Fecha

Nº Lista y grupo		Título de la lámina
	LASLAMINAS.ES	Vistas Diédricas de piezas 3

A

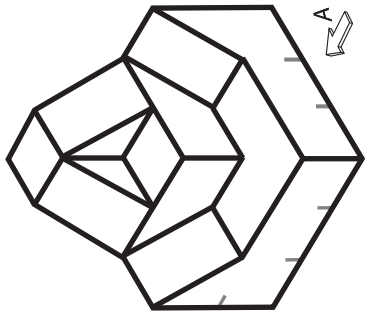

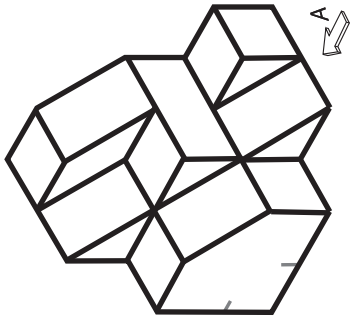

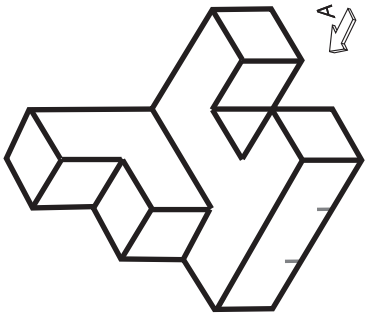

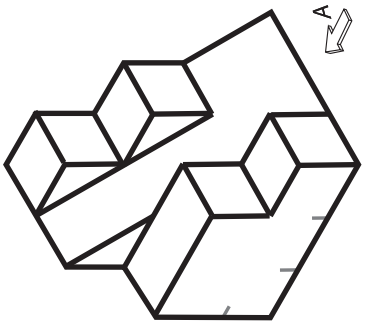

Apellido Apellido, Nombre

Fecha

Nº Lista y grupo

LASLAMINAS.ES

Título de la lámina

Vistas Diédricas de piezas 5

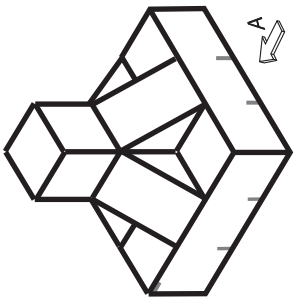

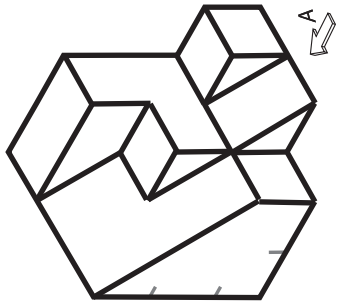

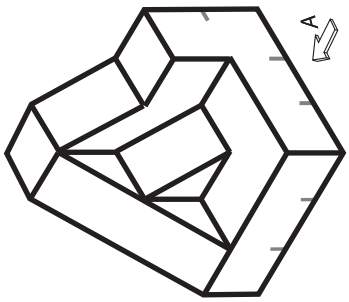

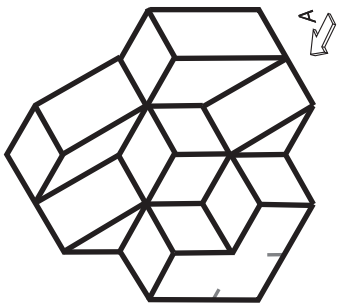

Apellido Apellido, Nombre

Fecha

Nº Lista y grupo

LASLAMINAS.ES

Título de la lámina

Vistas Diédricas de piezas 6

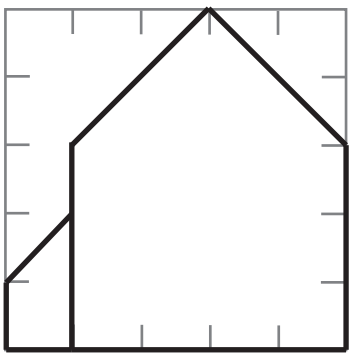

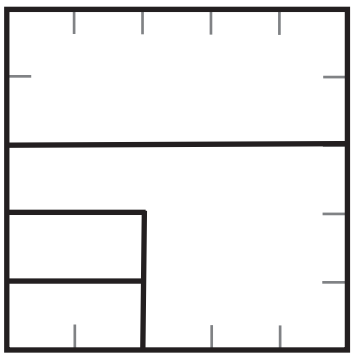

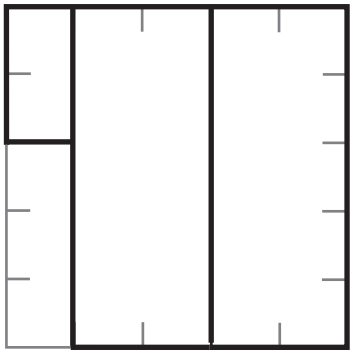

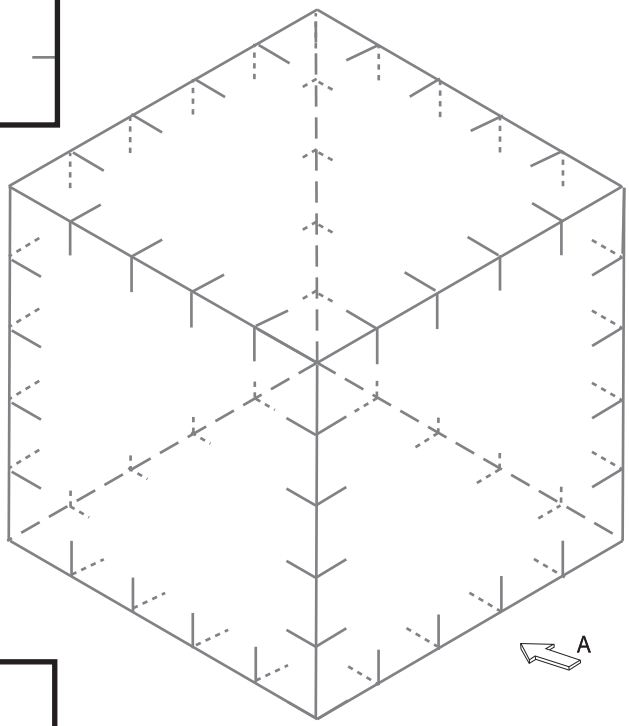

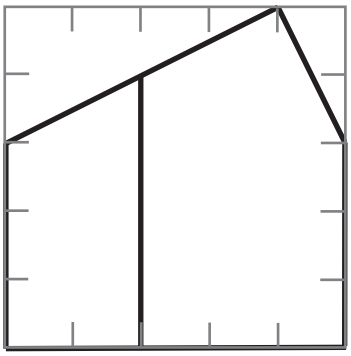

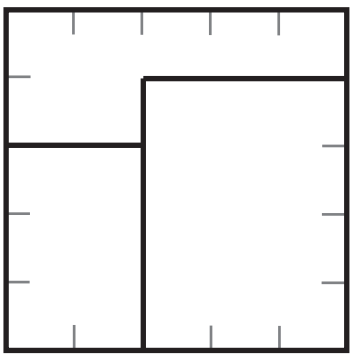

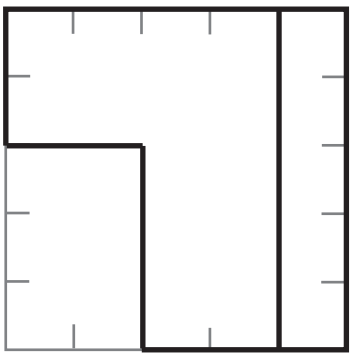

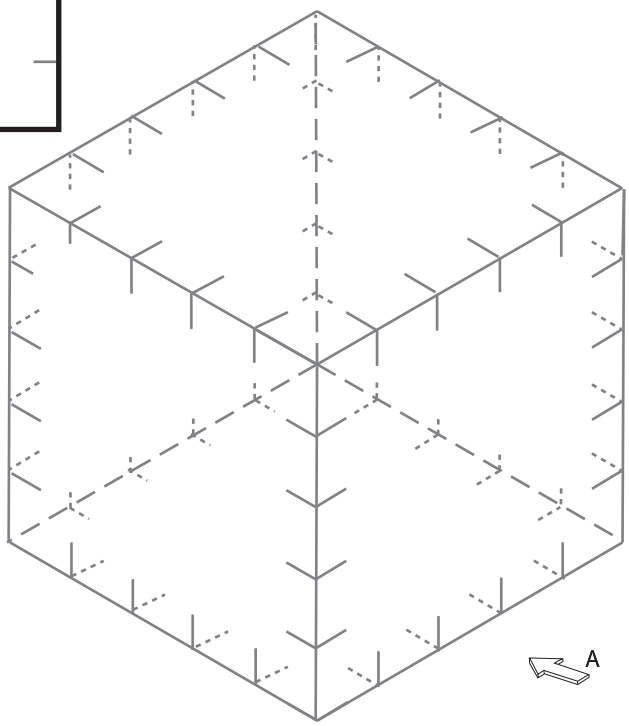

Apellido Apellido, Nombre		Fecha

Nº Lista y grupo		Título de la lámina
	LASLAMINAS.ES	Edificios en Isométrica a partir de las vistas diédricas 1

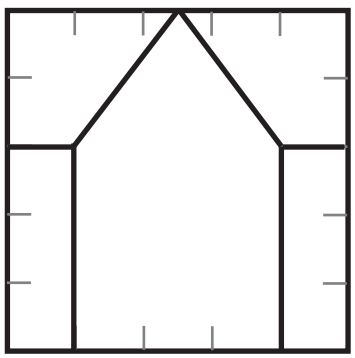

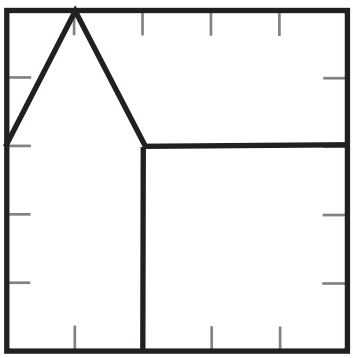

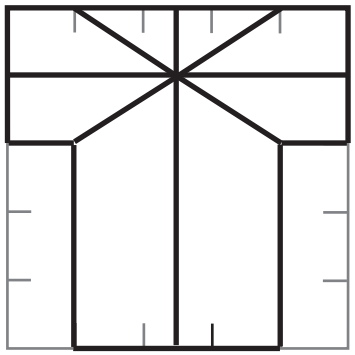

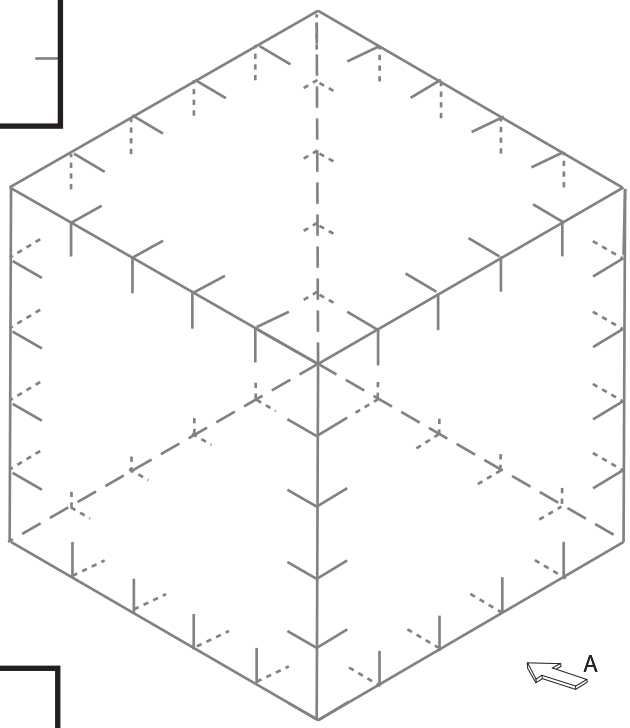

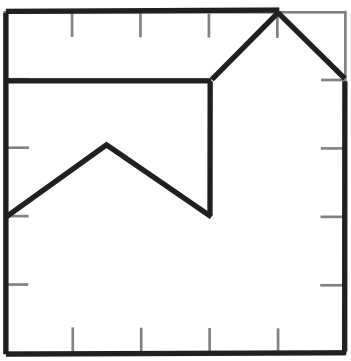

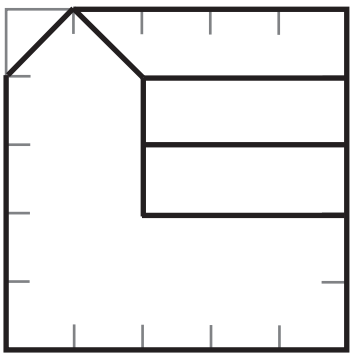

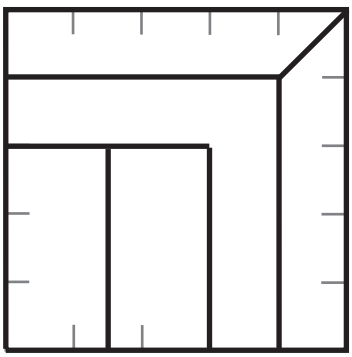

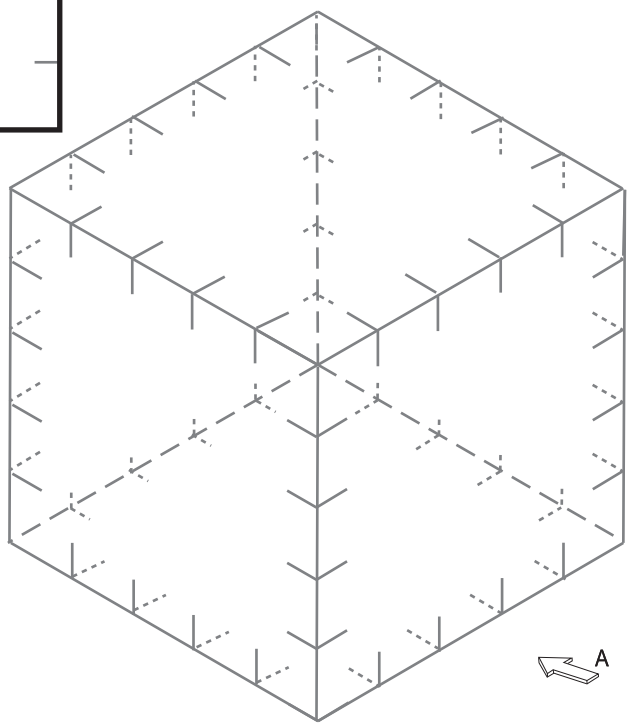

Apellido Apellido, Nombre		Fecha

Nº Lista y grupo		Título de la lámina
	LASLAMINAS.ES	Edificios en Isométrica a partir de las vistas diédricas 2

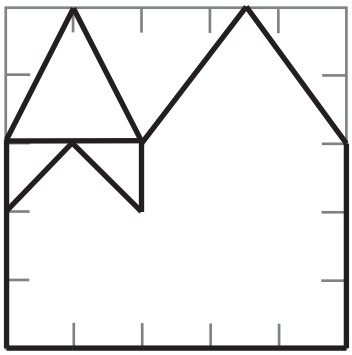

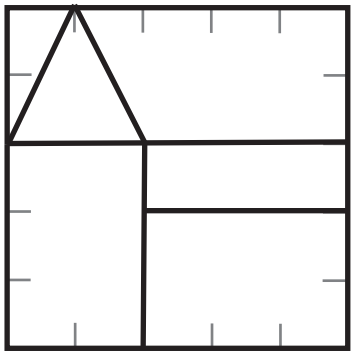

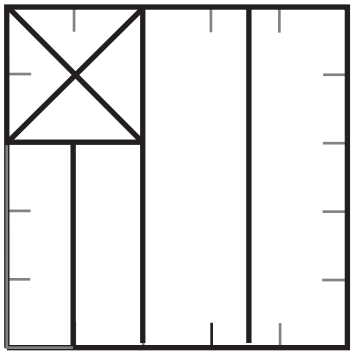

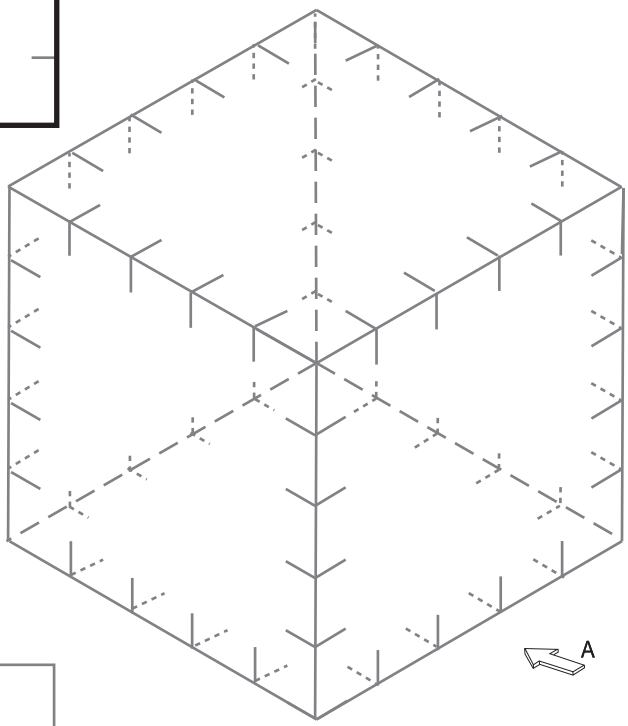

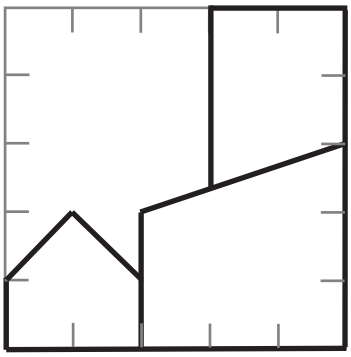

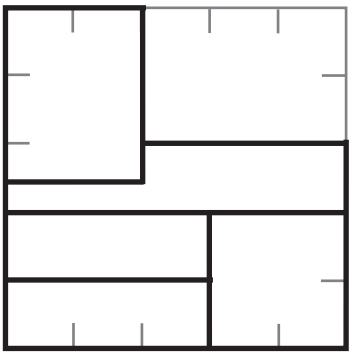

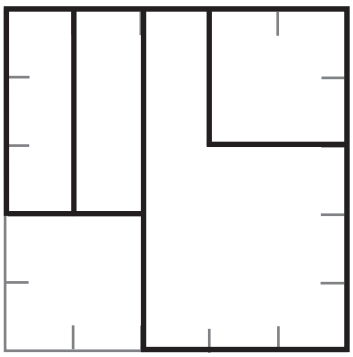

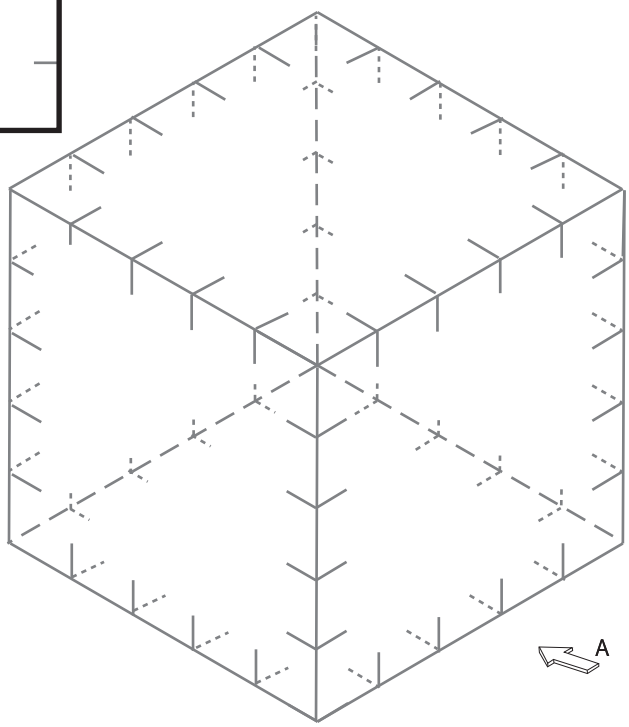

Apellido Apellido, Nombre		Fecha

Nº Lista y grupo		Título de la lámina
	LASLAMINAS.ES	Edificios en isométrica a partir de las vistas diédricas 3

PRINCIPIOS DE DISEÑO

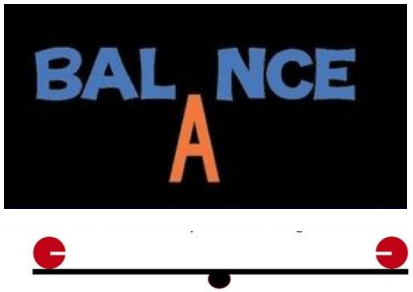

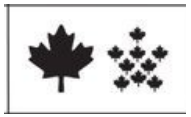

BaLAnCE

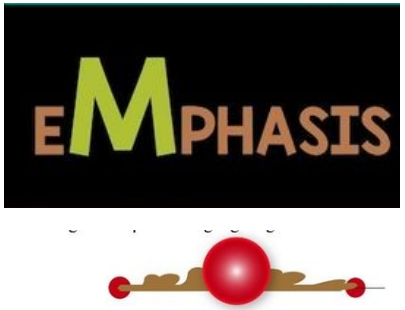

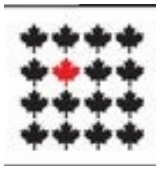

ENFASIS

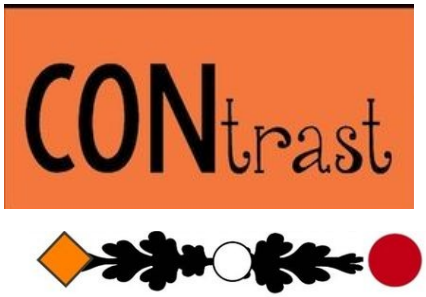

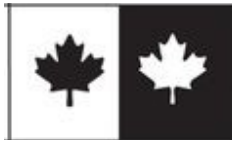

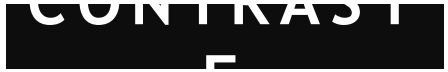

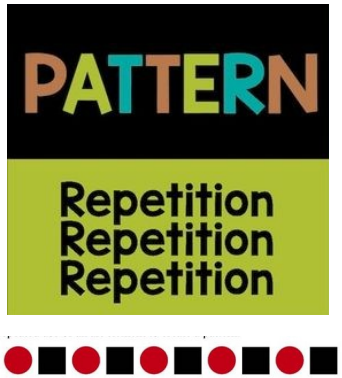

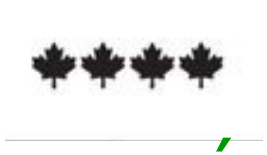

PaTrÓn

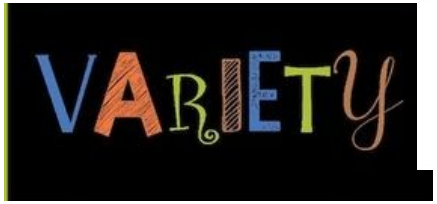

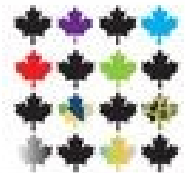

VaRIEDAD

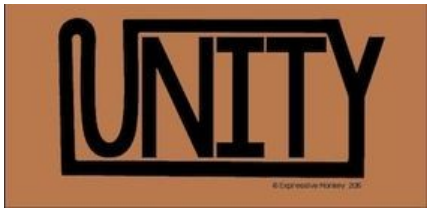

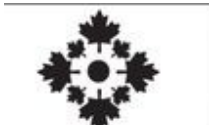

UNIDAD

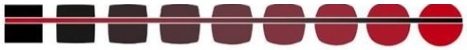

PRINCIPIOS DE DISEÑO

BaLANCE

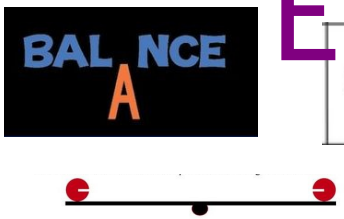

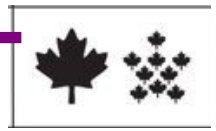

PaTrón

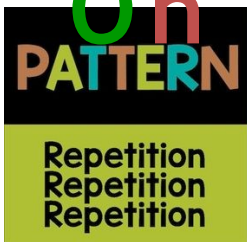

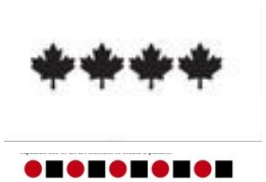

énFasis

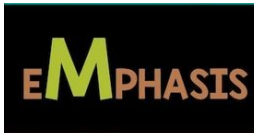

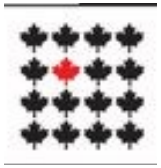

VaRIEDAD

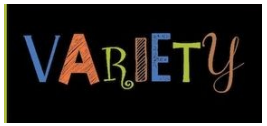

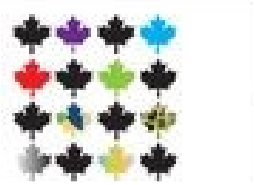

conTRASTE

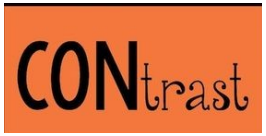

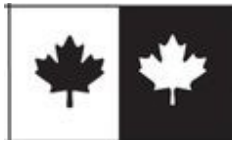

UNIDAD

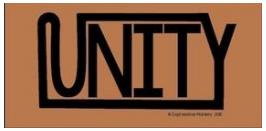

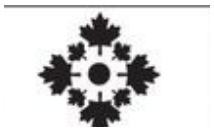